Mandala Rätsel

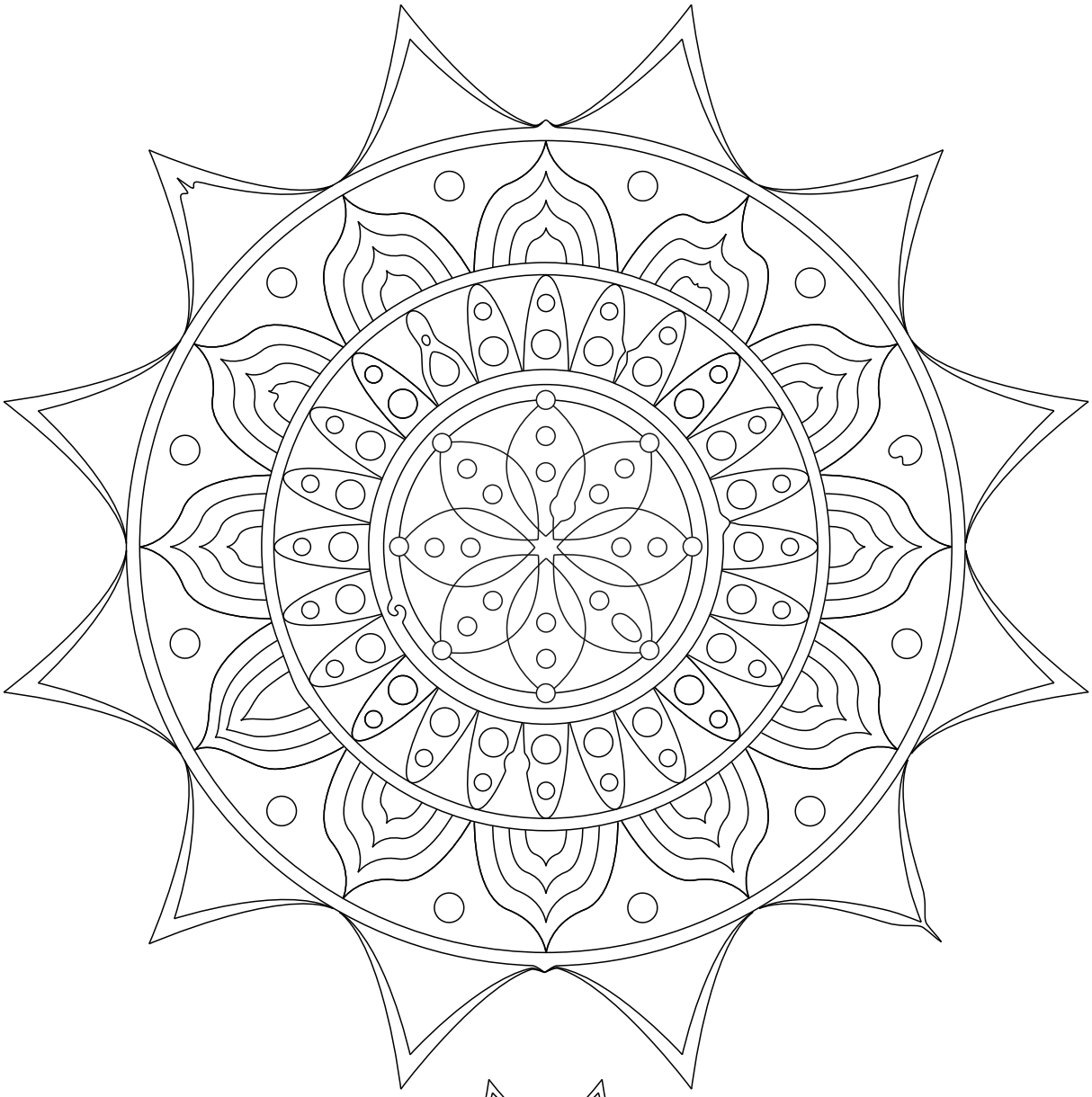

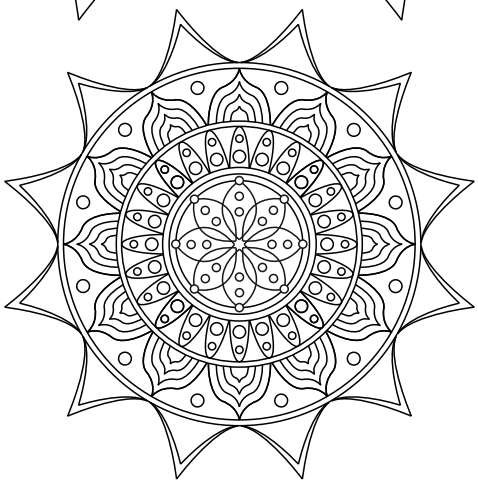

Kreise alle Bereiche ein, wo sich das obere Mandala verändert hat.
Finde alle 15 Fehler im Muster?

Original Mandala

Lösung auf Seite 2

Mandala Rätsel

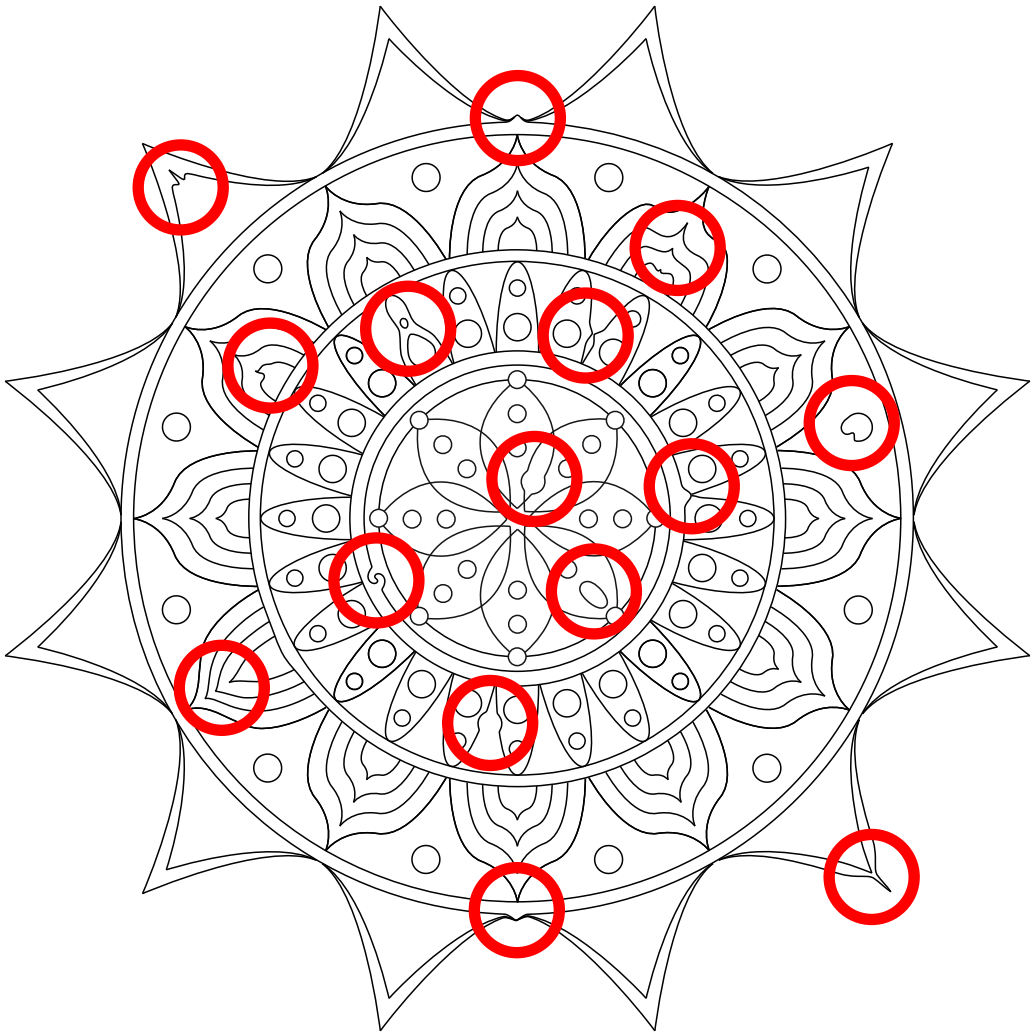

Lösung